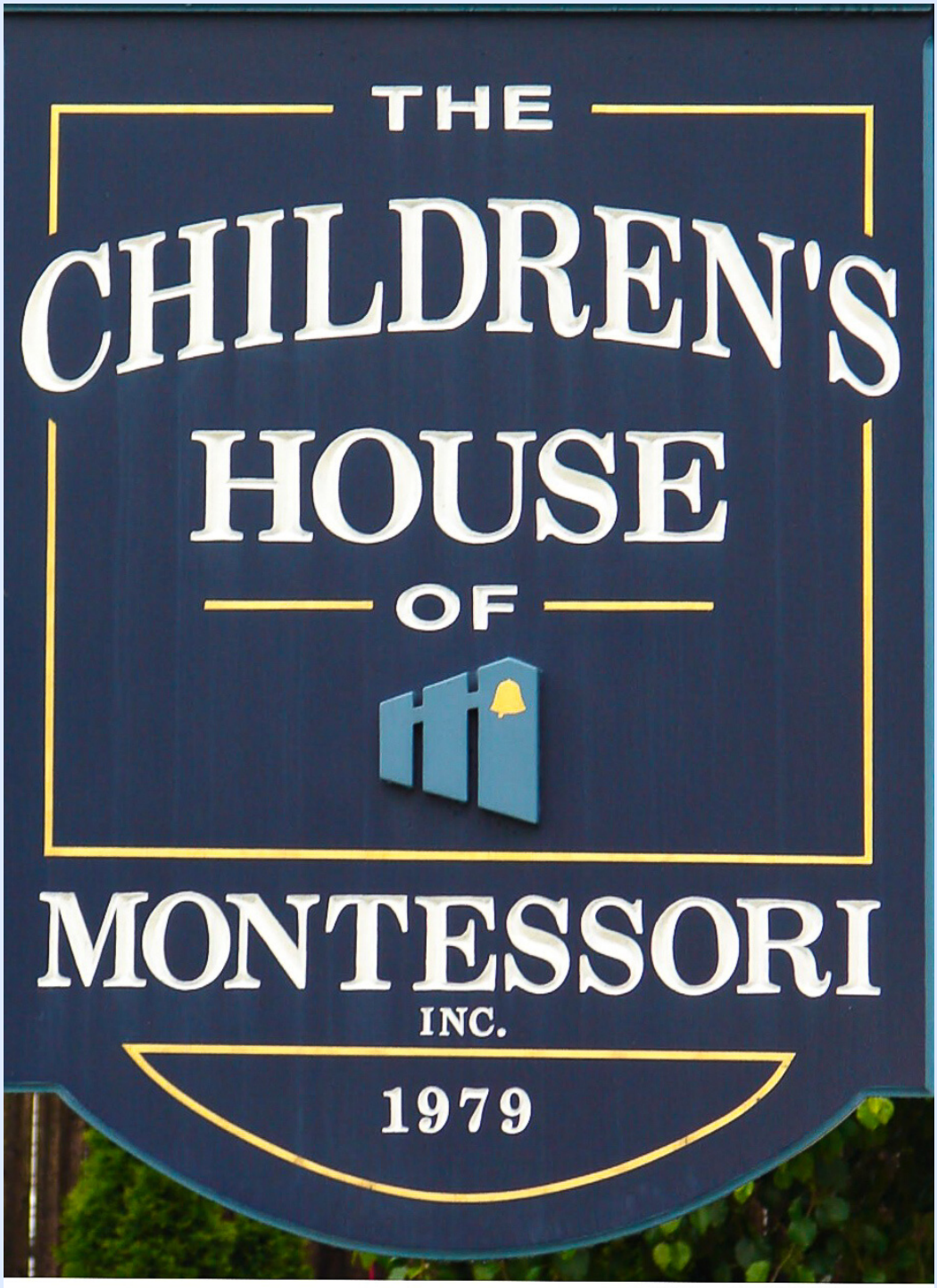

AT-HOME WORKBOOK

SECOND YEAR STUDENTS

VOLUME 1 • SPRING 2020

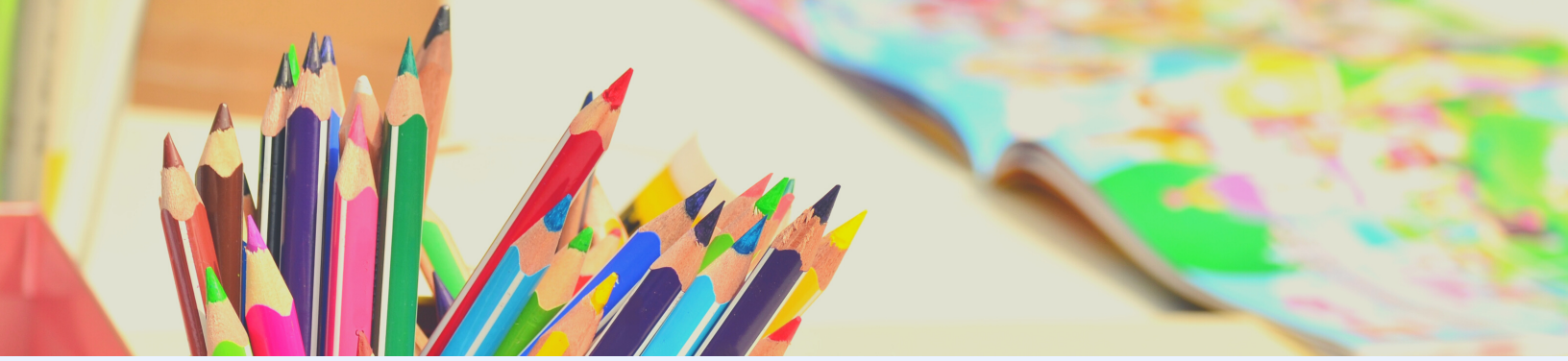

DEAR PARENTS,

The following worksheets and exercises are designed to spark curiosity and bring joy to your child / children.

The contents are categorized by Language Arts and Mathematics, and have been selected according to the number of years that your child has been enrolled in our Early Childhood Program.

We hope you and your children enjoy!

Warmest Regards,
Carolyn Chapman
HEAD OF SCHOOL

CONTENTS:

- LANGUAGE ARTS
- MATHEMATICS

LANGUAGE ARTS

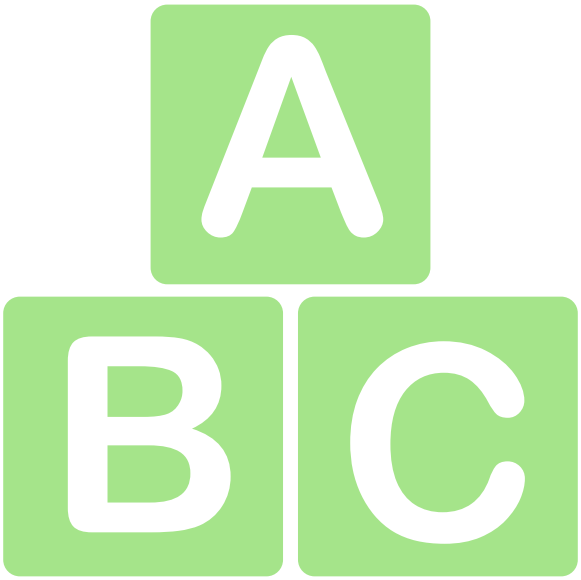

Fill in the first letter.

h s	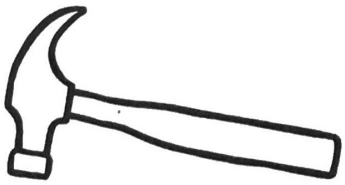 ___ ammer	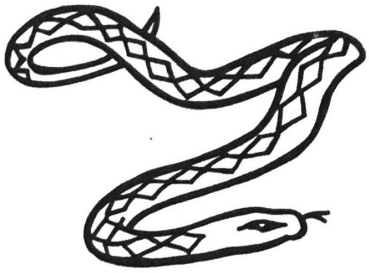 ___ nake
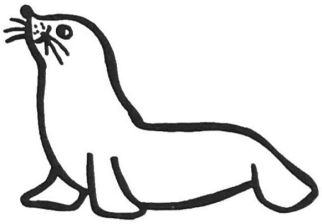 ___ eal	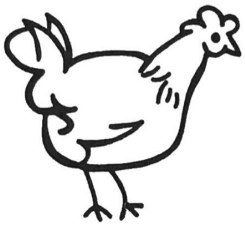 ___ en	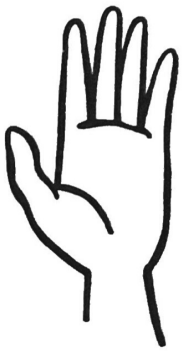 ___ and
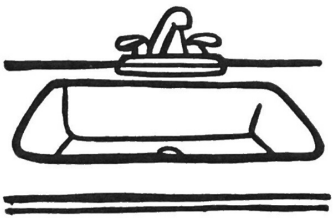 ___ ink	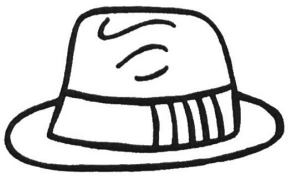 ___ at	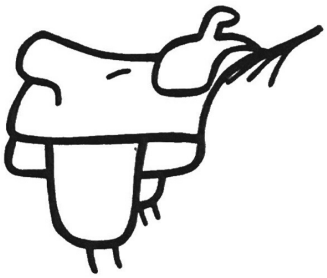 ___ addle

h s	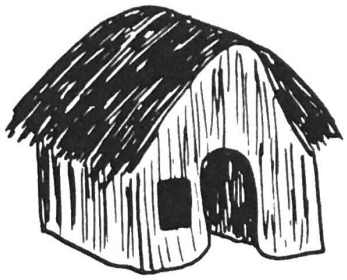 ___ ut	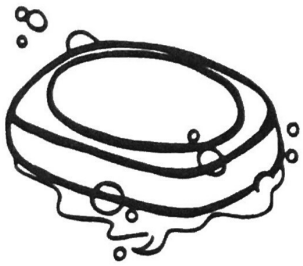 ___ oap
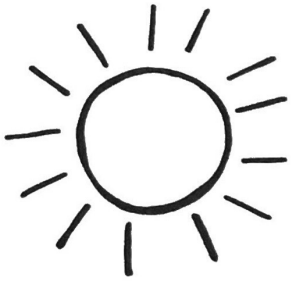 ___ un	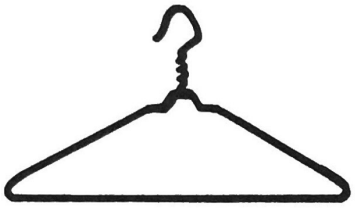 ___ anger	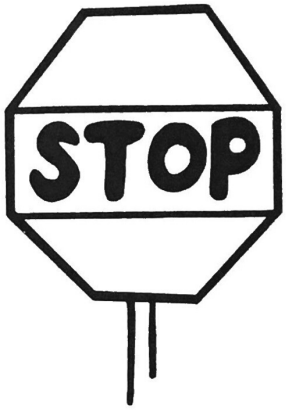 ___ top
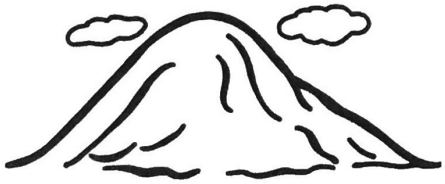 ___ ill	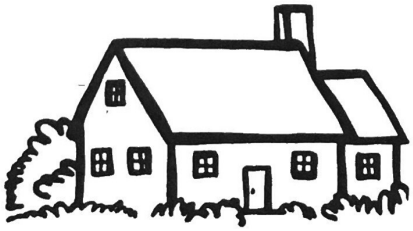 ___ ome	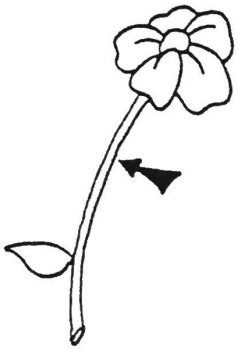 ___ tem

Trace the letters.

a a a a a a a a

h h h h h h h h

s s s s s s s s s s

t t t t t t t t t t

n n n n n n n n

Trace the letters and color the pictures.

A A

a a

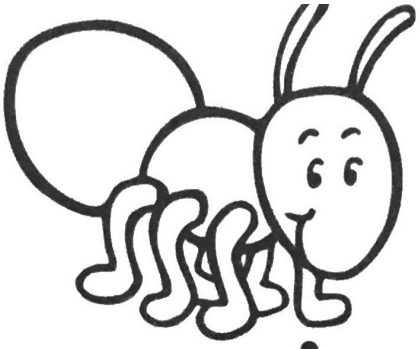

a nt

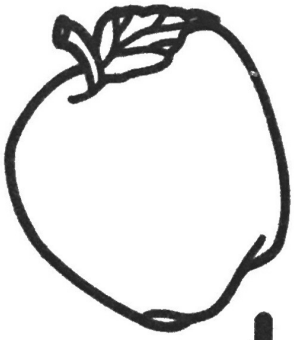

a pple

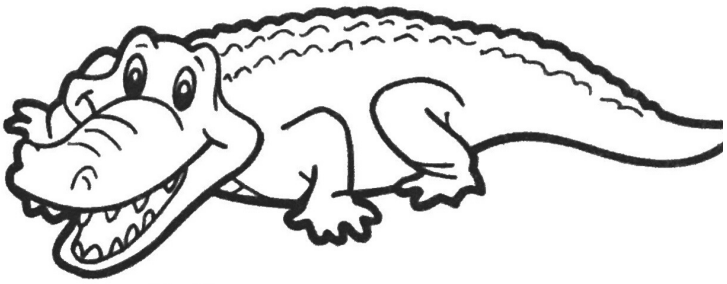

a lligator

Trace the letters and color the pictures.

S

s

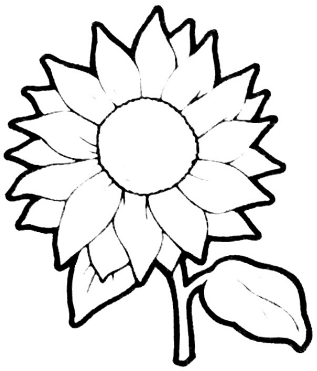

sunflower

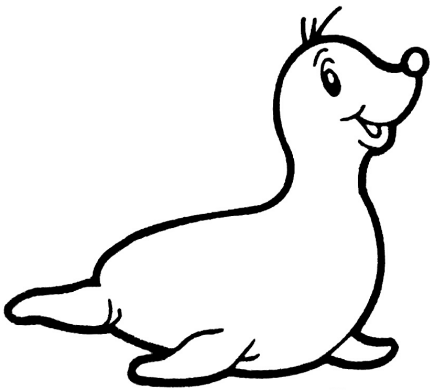

seal

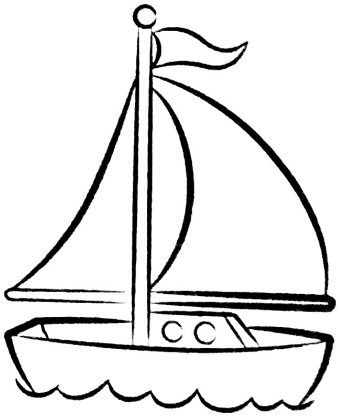

sailboat

Trace the letters and color the pictures.

H

h

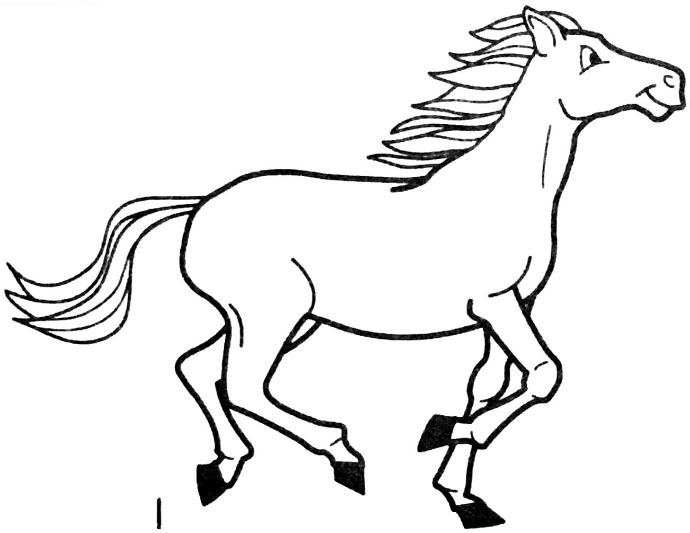

horse

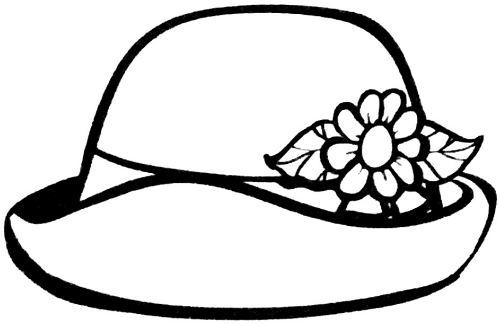

hat

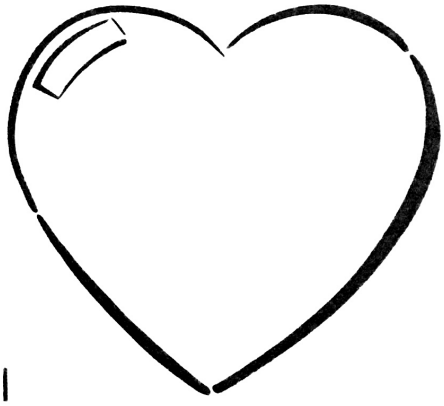

heart

Trace the word and color the pictures.

red red

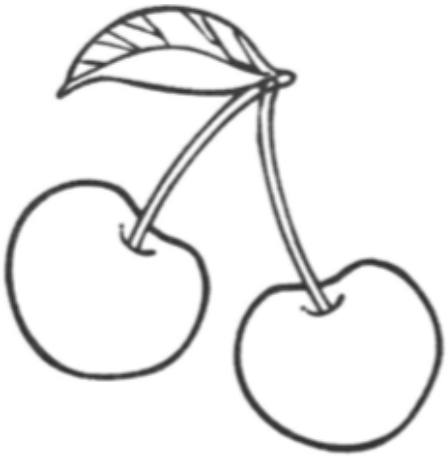

cherries

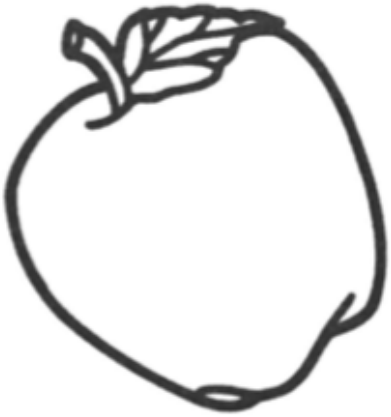

apple

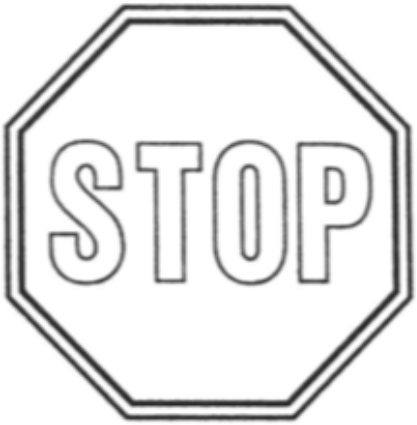

sign

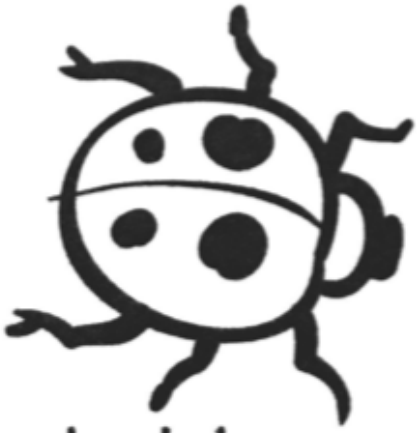

ladybug

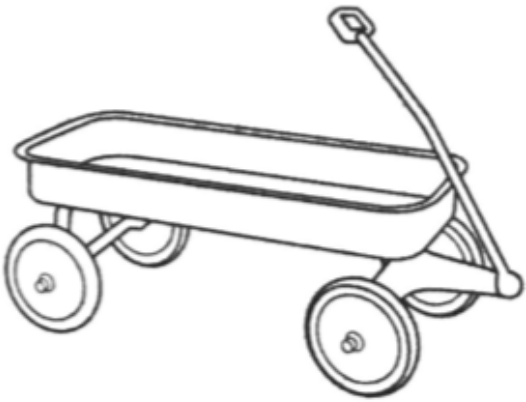

wagon

Trace the word and color the pictures.

blue blue

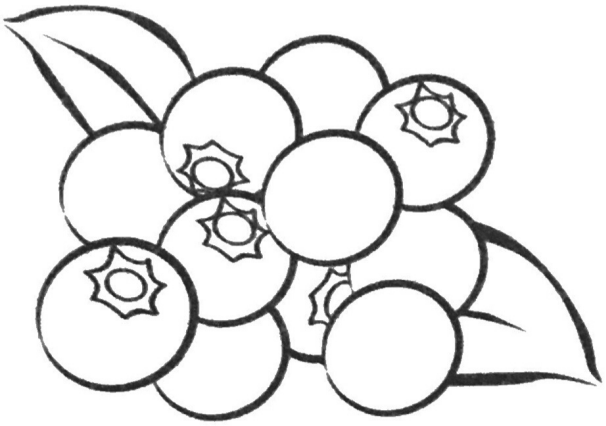

blueberries

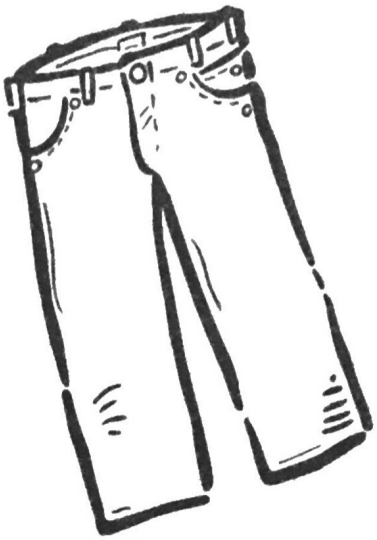

jeans

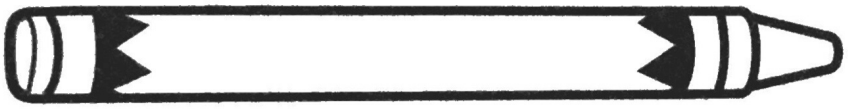

crayon

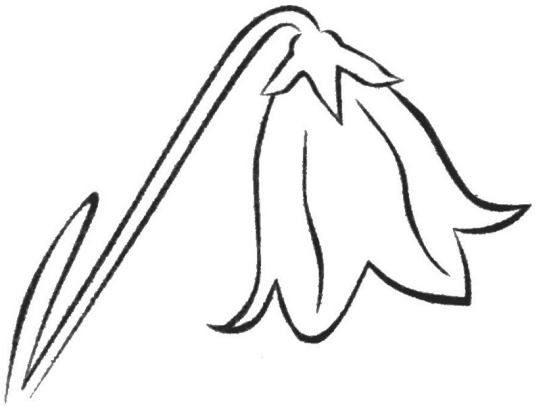

bluebell

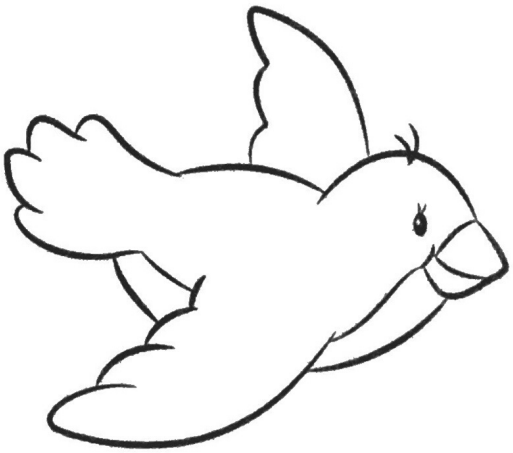

bluebird

Where does it belong?

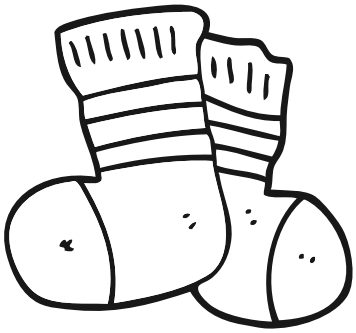

belong in a

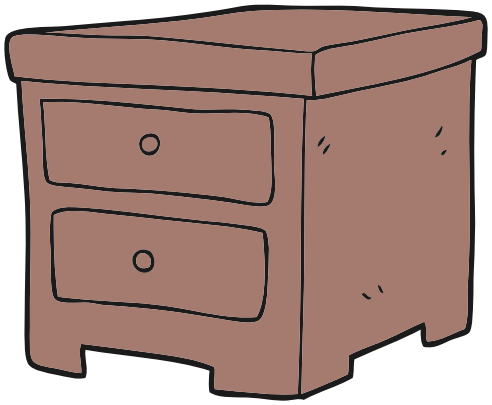

Draw a line to where each thing **belongs.**

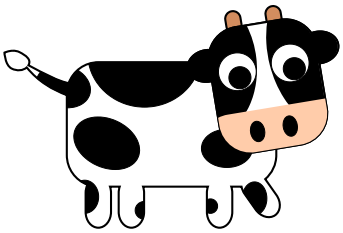

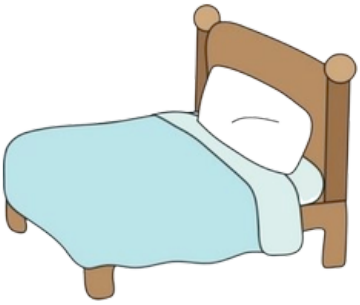

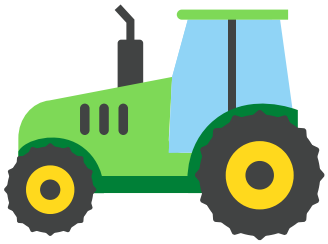

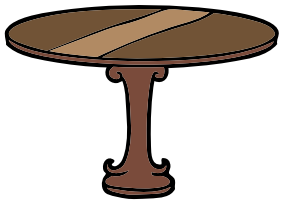

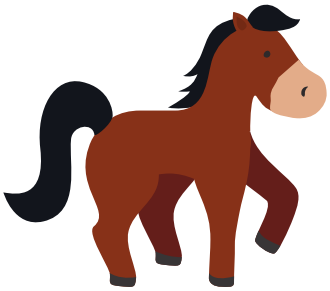

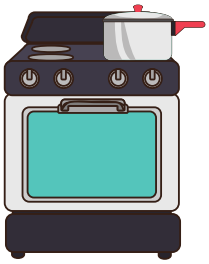

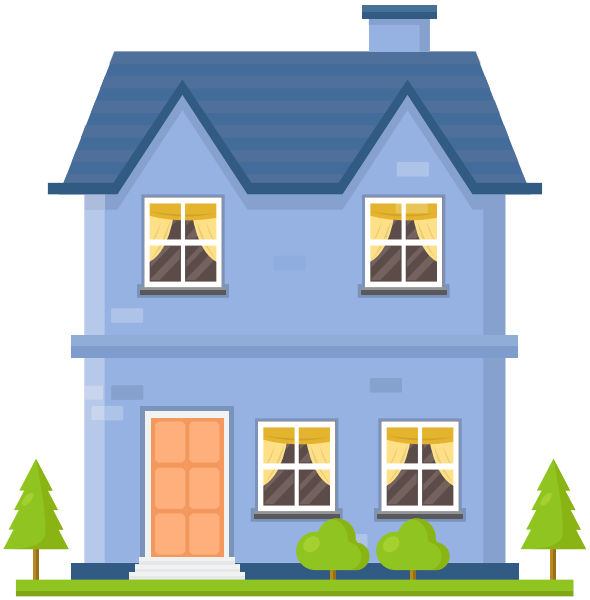

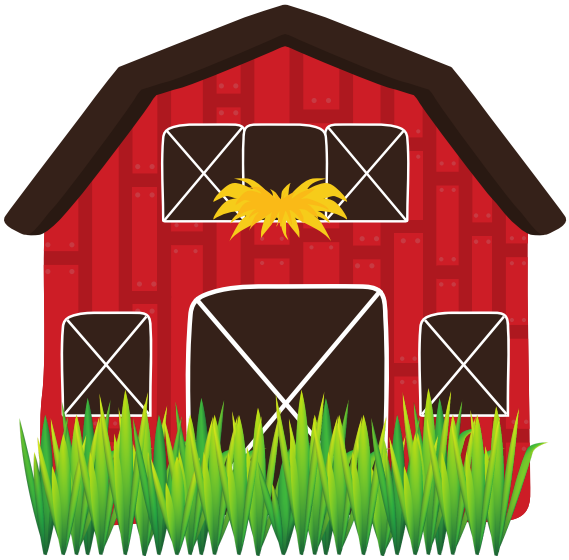

Draw a line to where each thing **belongs.**

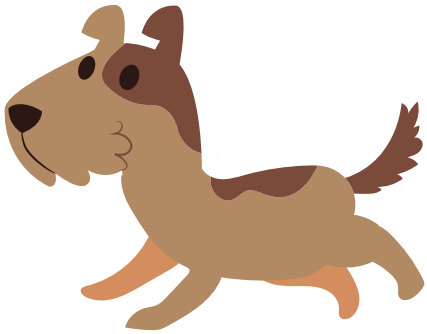

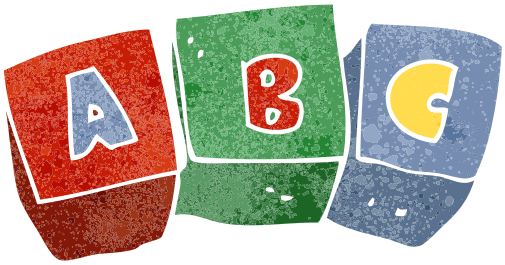

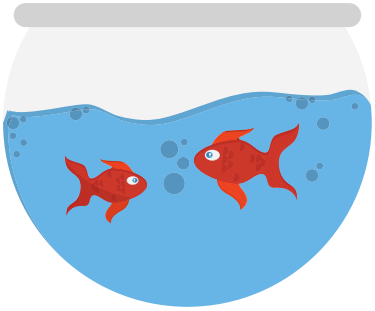

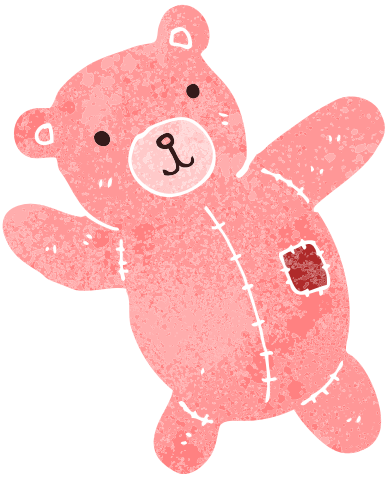

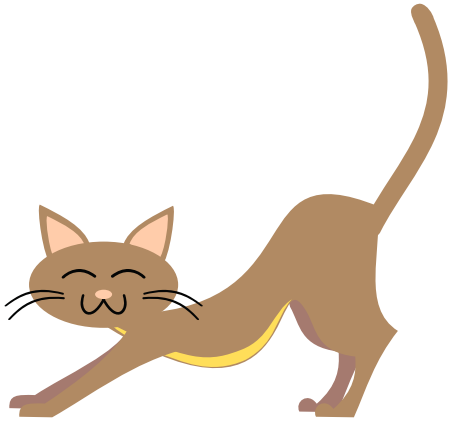

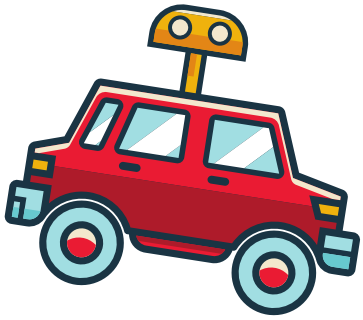

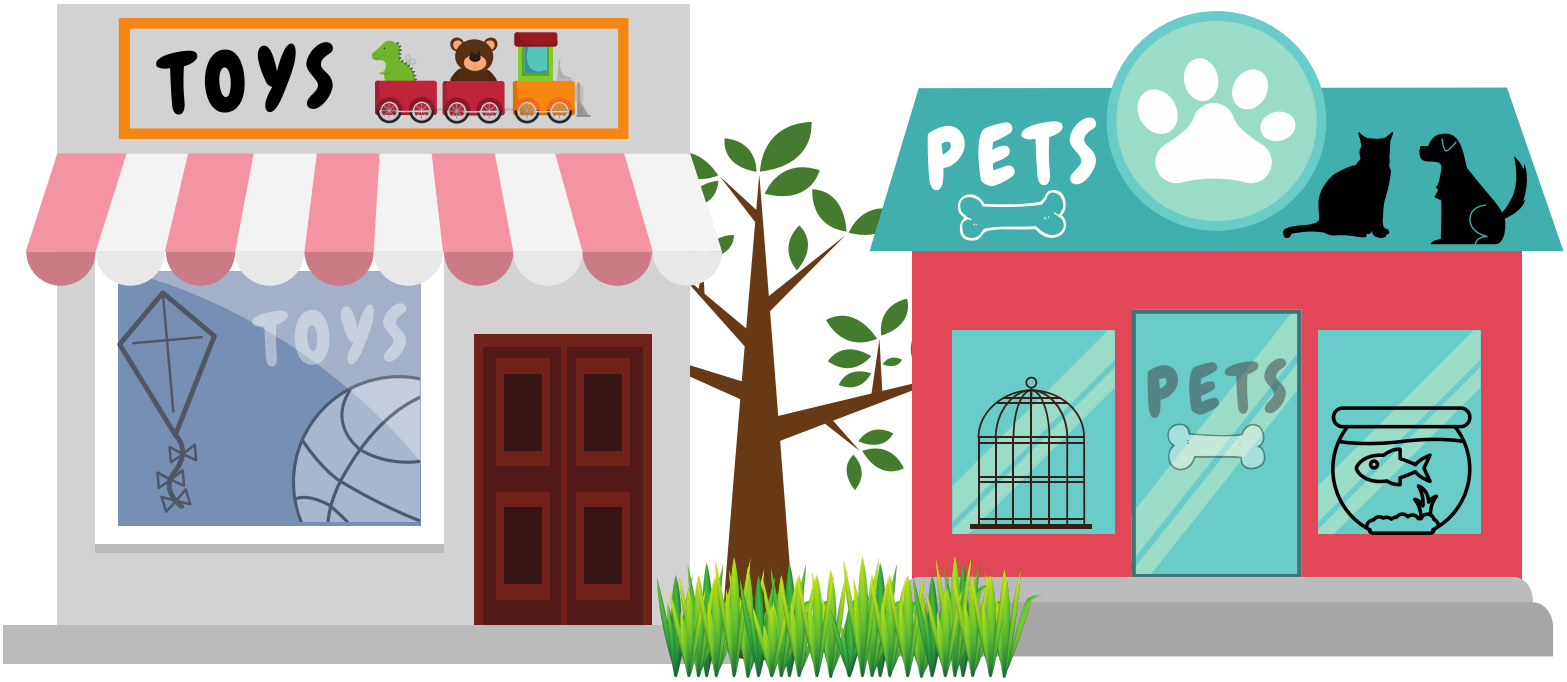

MATHEMATICS

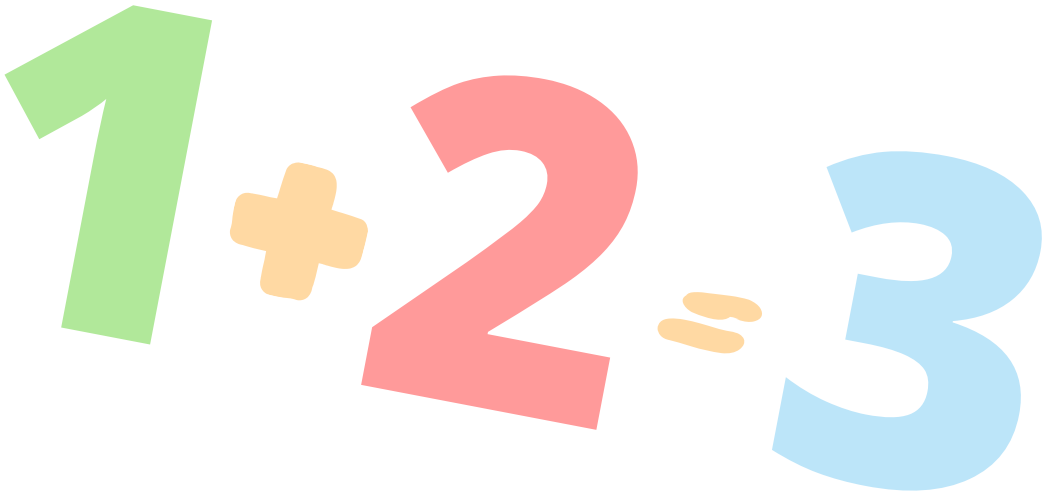

I SPY: ALIENS

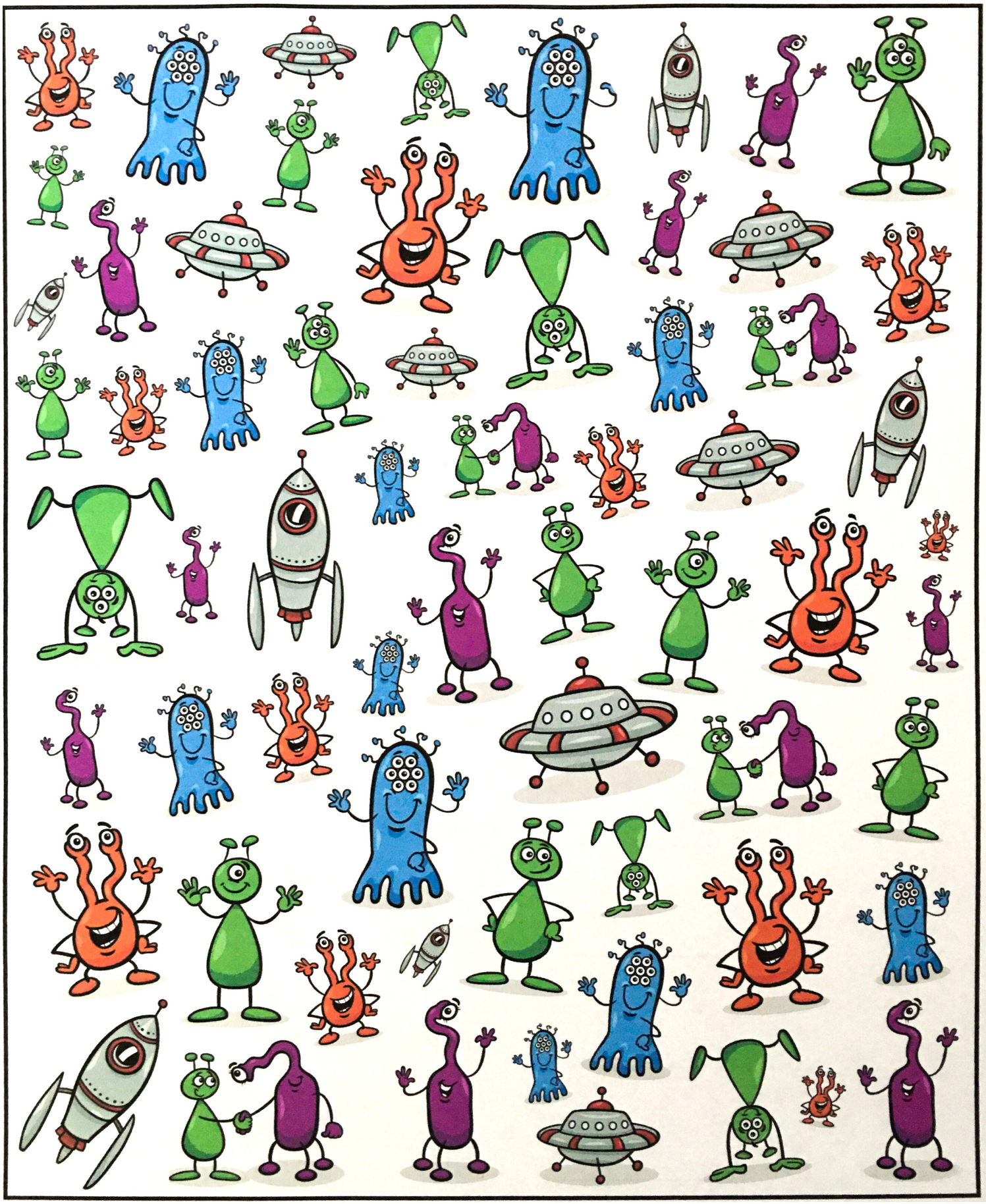

I SPY: ALIENS

Write down the number of each item that you found.

_____ Two aliens 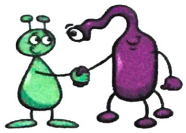

_____ Blue alien 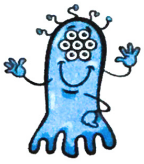

_____ Alien doing a handstand 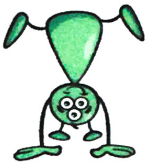

_____ Two-eyed alien 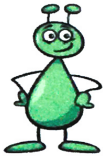

_____ Three-eyed alien 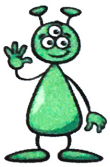

_____ One-eyed alien 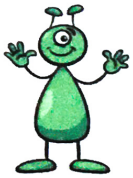

_____ Purple alien 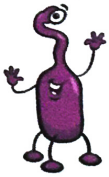

_____ Red alien 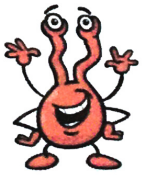

_____ Rocket 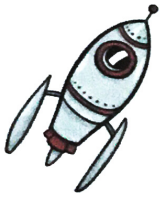

_____ UFO 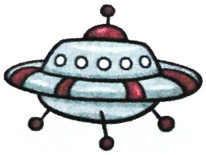

Trace the number.

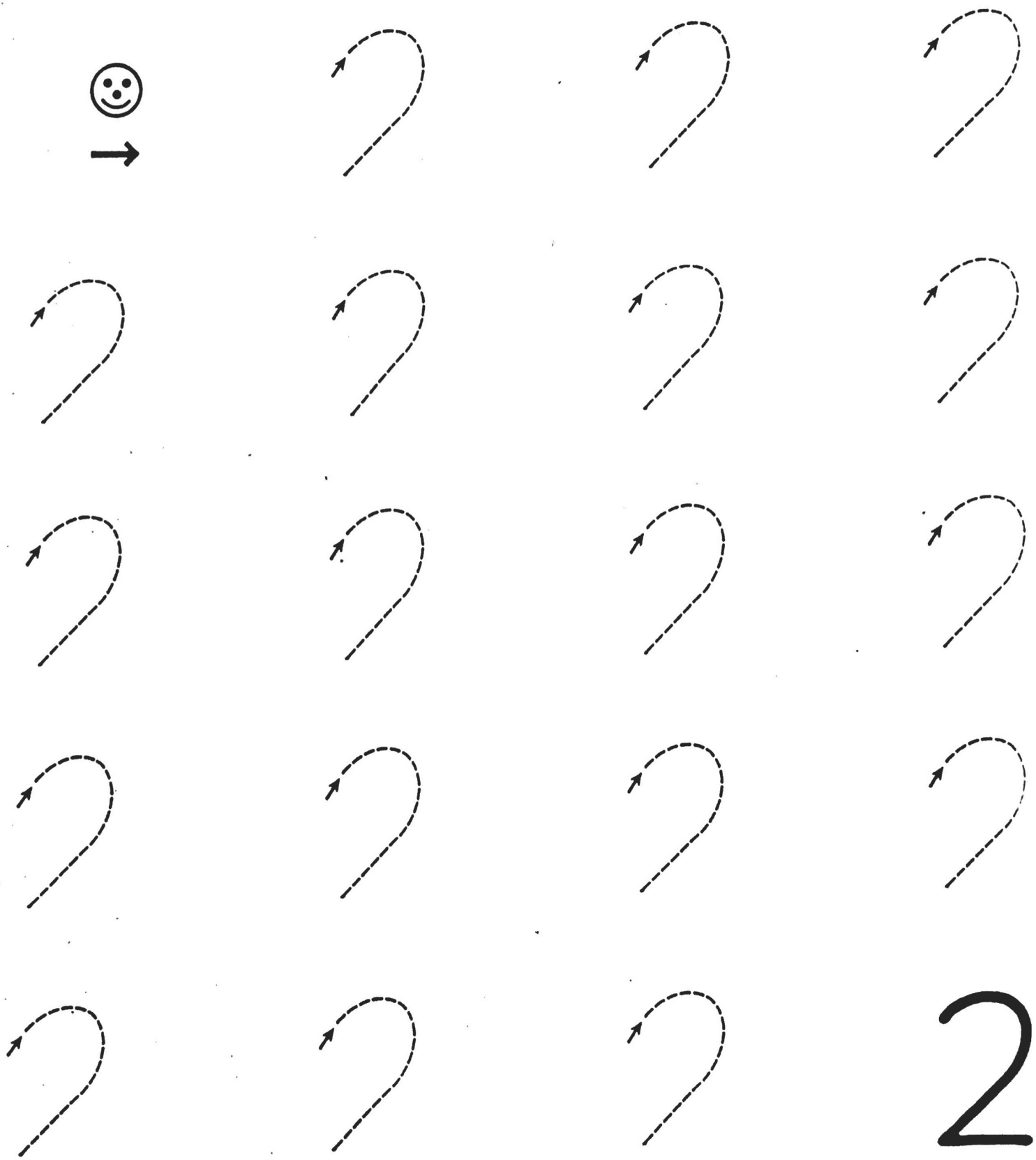

Trace the number.

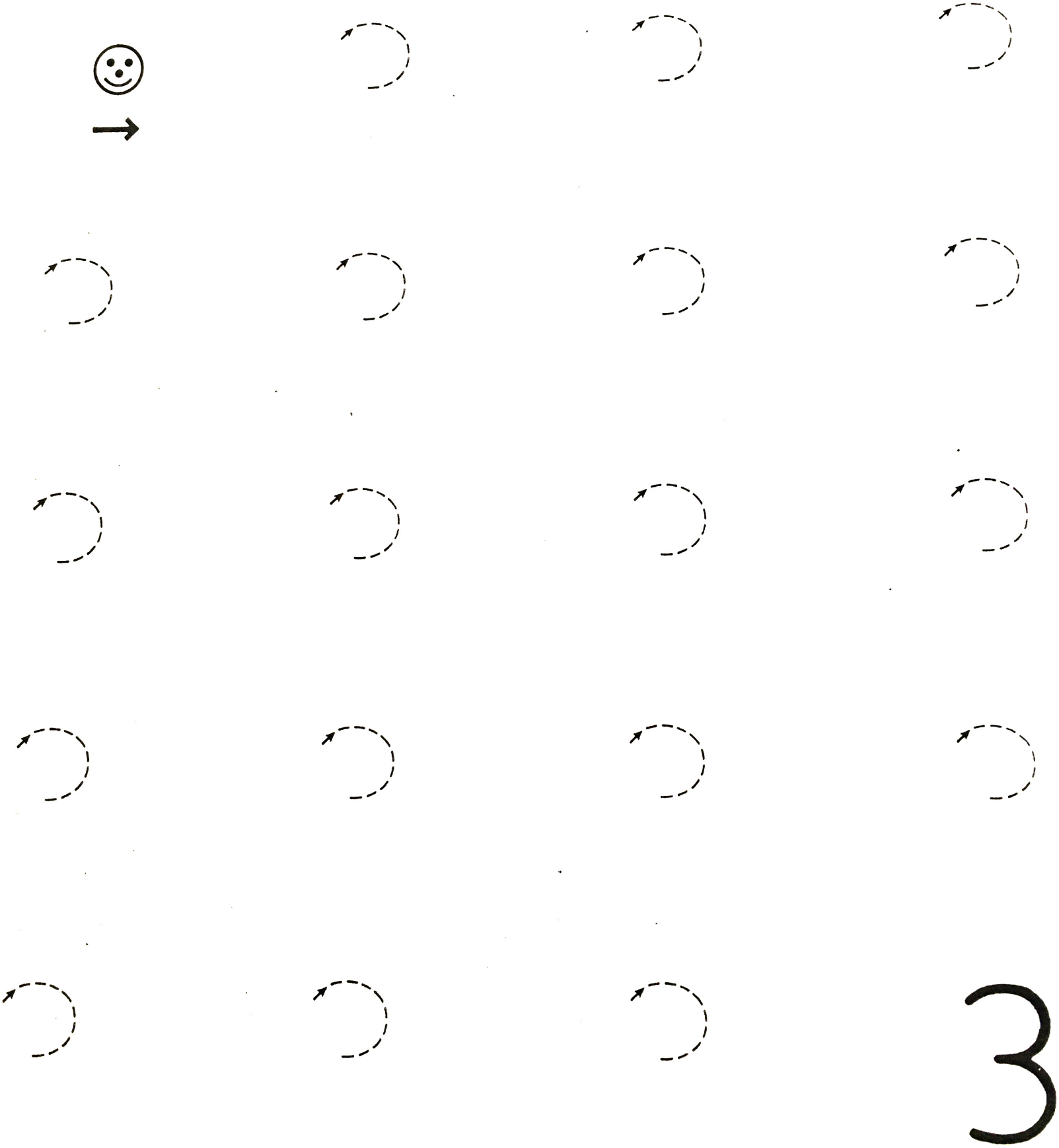

0	1	2	3	4
0	1	2	3	4

0	1	2	3	4
0	1	2	3	4

Write down the sum of each equation.

4	+	2	=	
9	+	9	=	
8	+	7	=	
9	+	6	=	
5	+	7	=	
7	+	6	=	
5	+	0	=	
4	+	9	=	

3	+	8	=	
6	+	5	=	
2	+	7	=	
8	+	5	=	
9	+	2	=	
4	+	3	=	
6	+	0	=	
5	+	9	=	

	+		=	
	+		=	
	+		=	

Measurement: Length In Inches

Write the number of inches.

1.

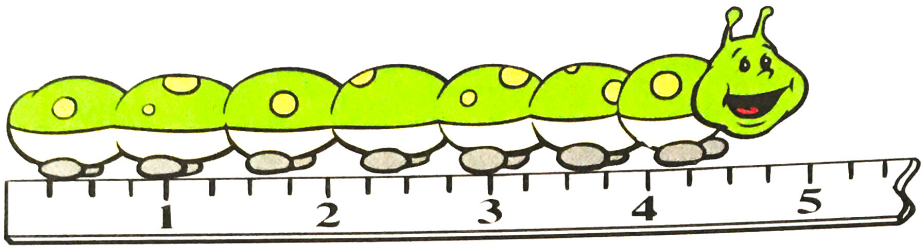

5 inch(es) long

2.

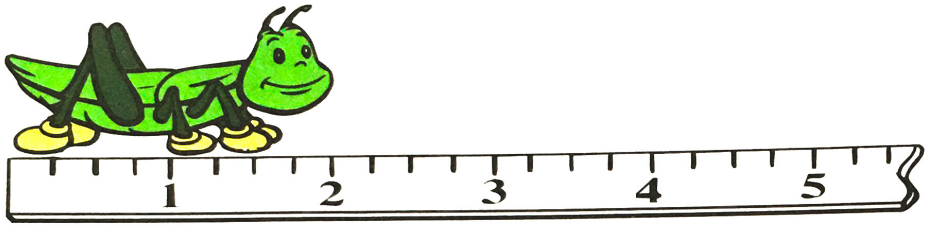

_____ inch(es) long

3.

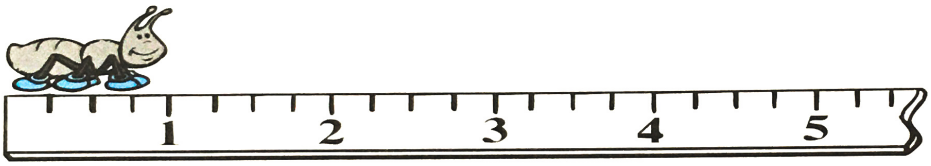

_____ inch(es) long

4.

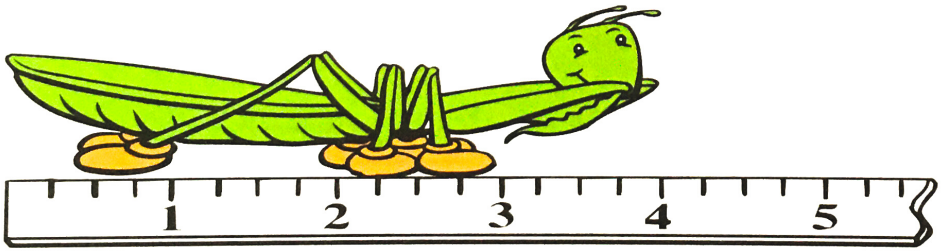

_____ inch(es) long

5.

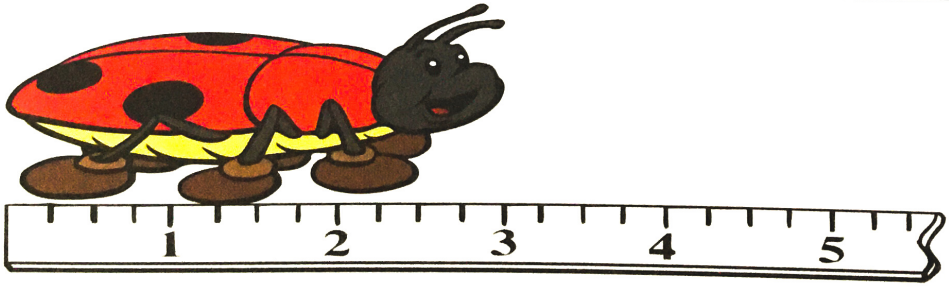

_____ inch(es) long

Circle the correct number sentence.

1.

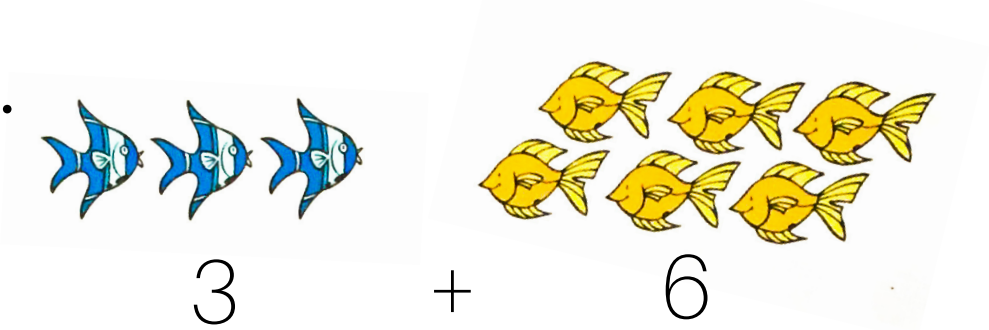

3 + 7 = 10

3 + 6 = 9

2.

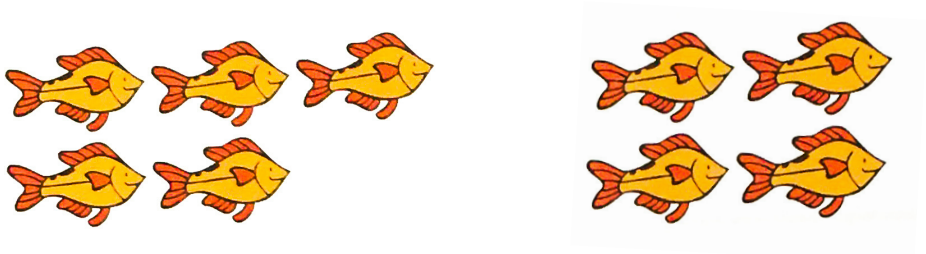

5 + 4 = 9

5 + 5 = 10

3.

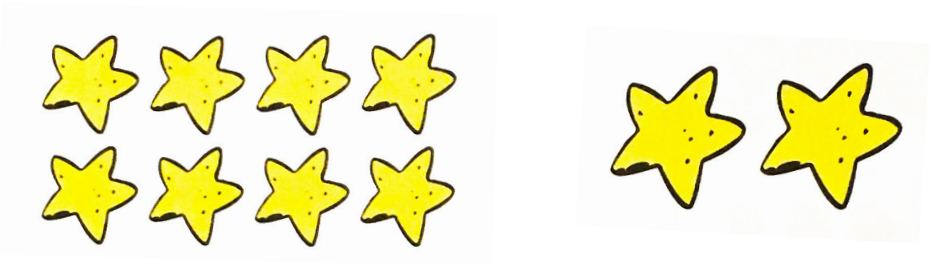

7 + 3 = 10

8 + 2 = 10

4.

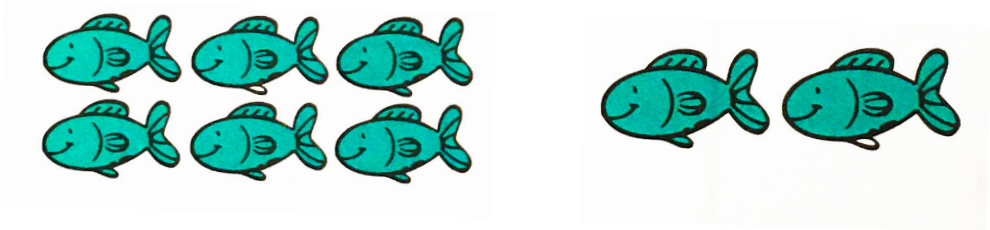

6 + 3 = 9

6 + 2 = 8

5.

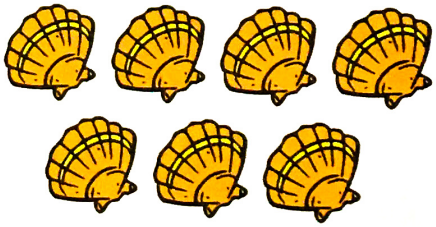

0 + 7 = 7

6 + 1 = 7

6.

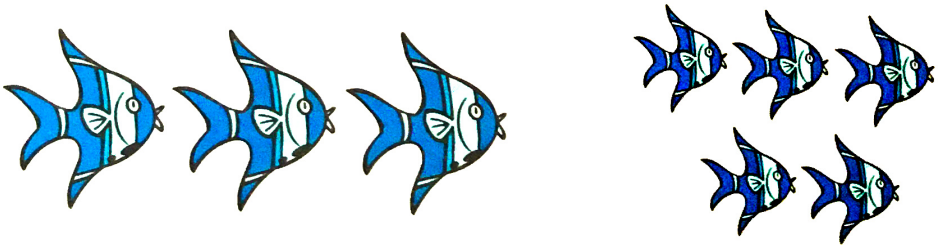

3 + 6 = 9

3 + 5 = 8